पुणा International School
Shree Swaminarayan Gurukul, Zundal

SUMMATIVE ASSIGNMENT -1 2022-23	
Grade – Nursery	Subject-Maths
Syllabus – FROM TEXTBOOK	

Q.1

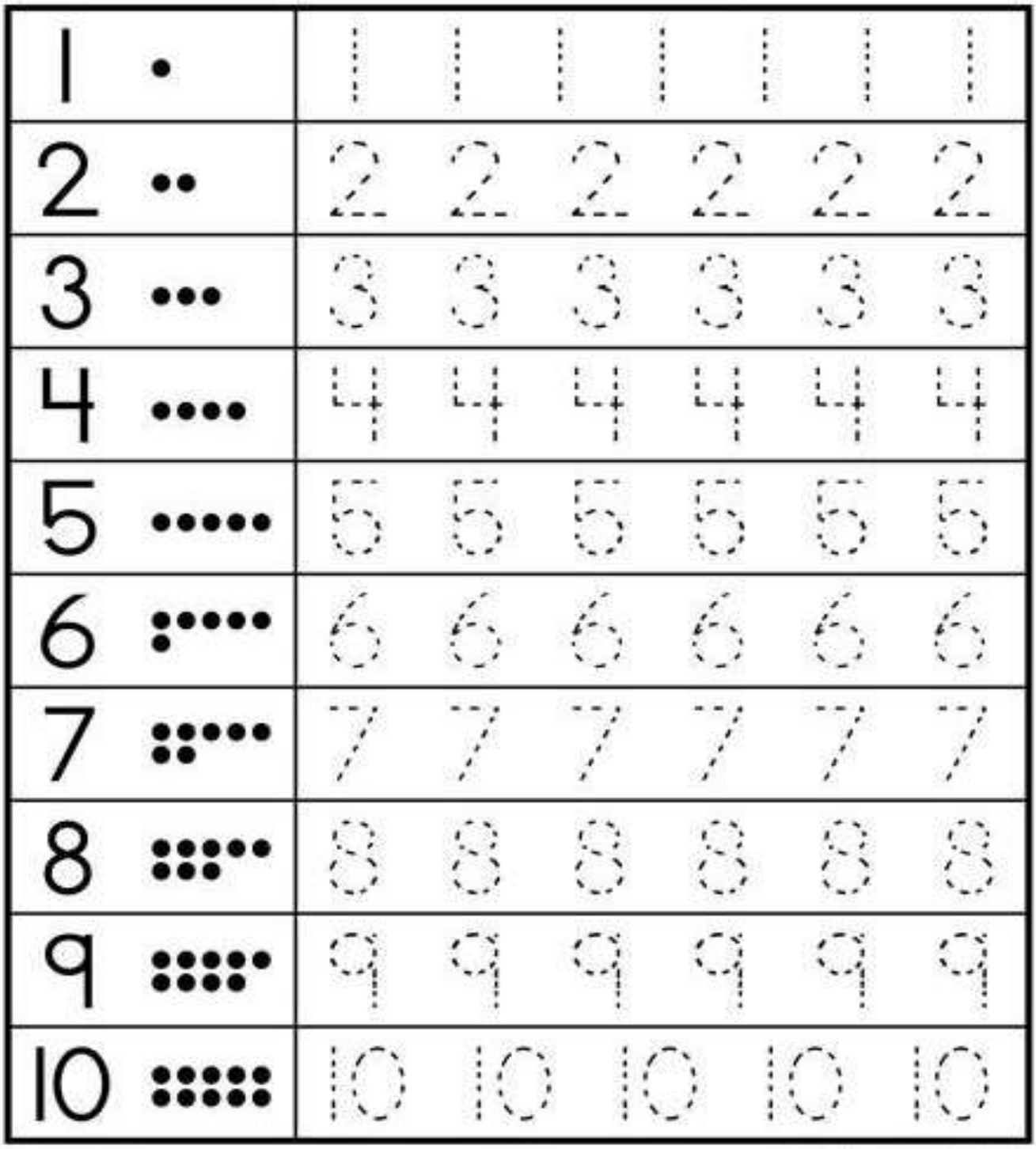

Trace the Number 1 to 10.

Q.2

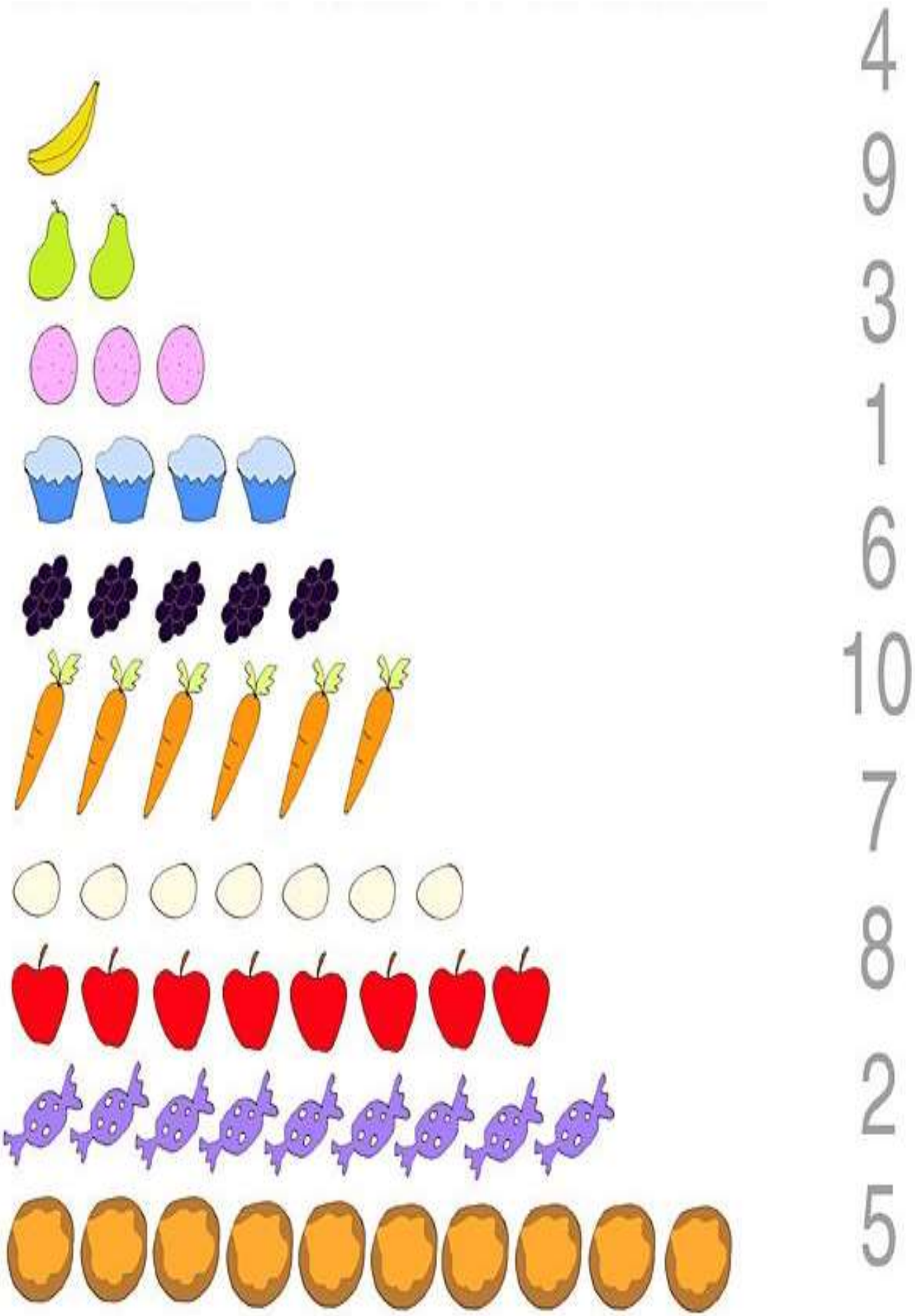

Count and match with correct numbers.

Q.3

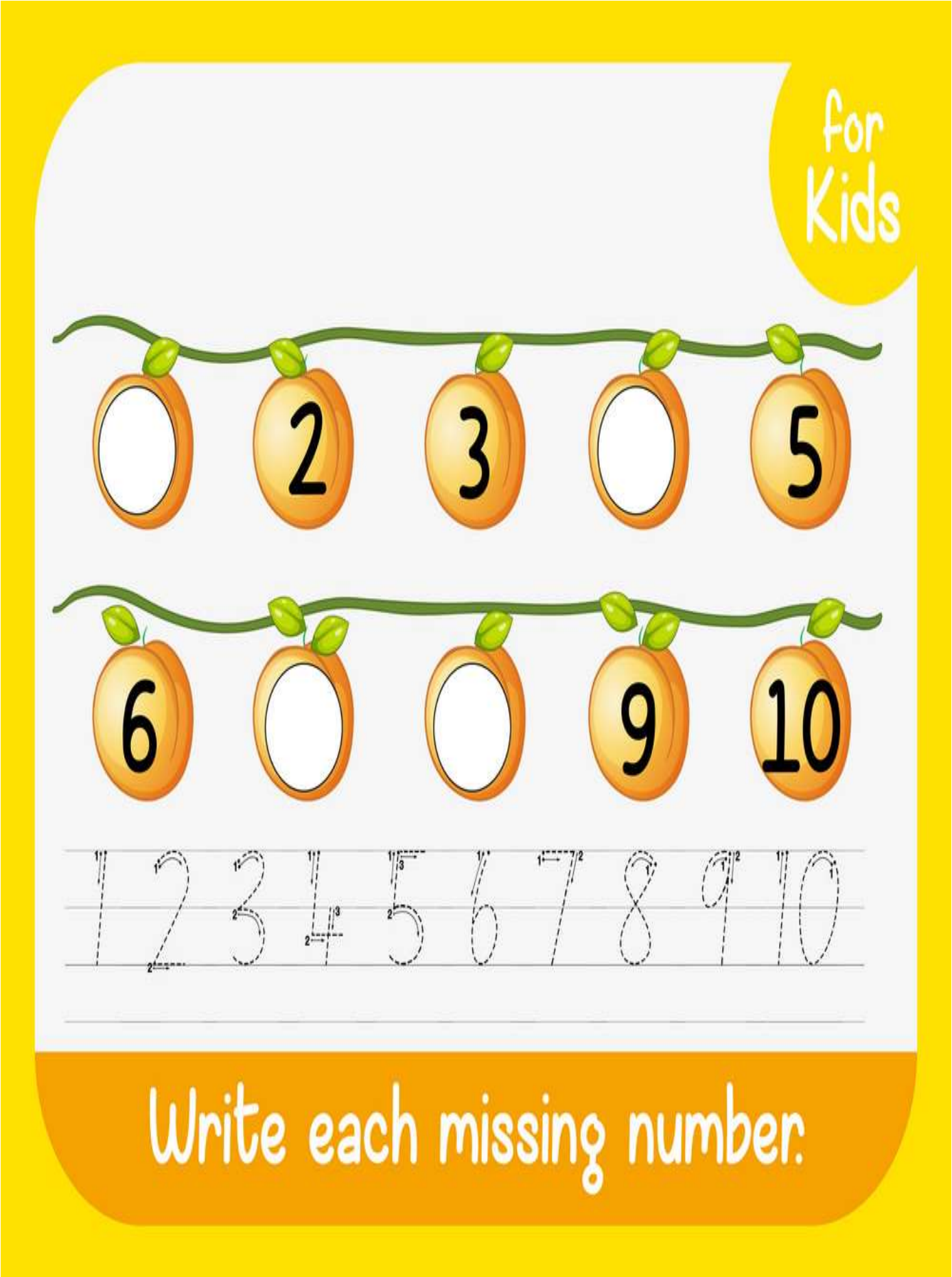

writhe missing numbers in 1 to 10.

Q.4

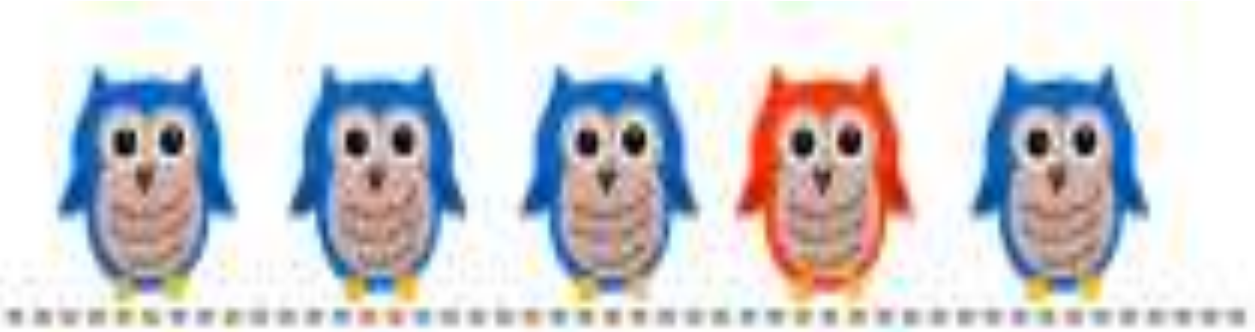

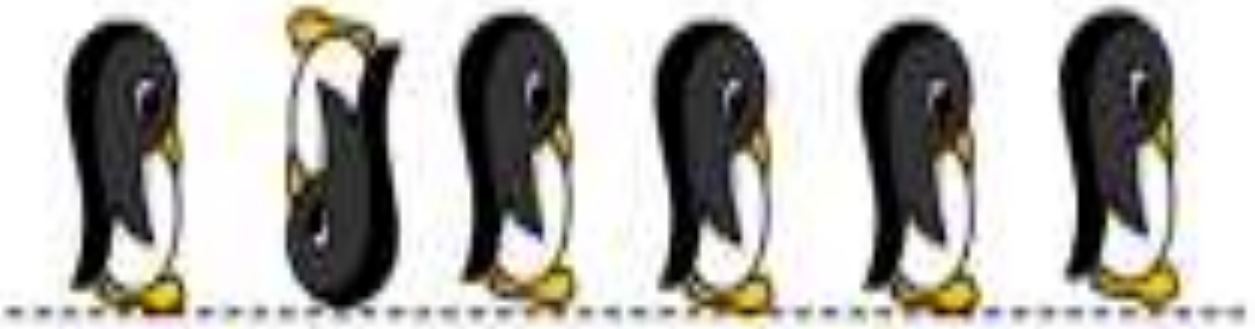

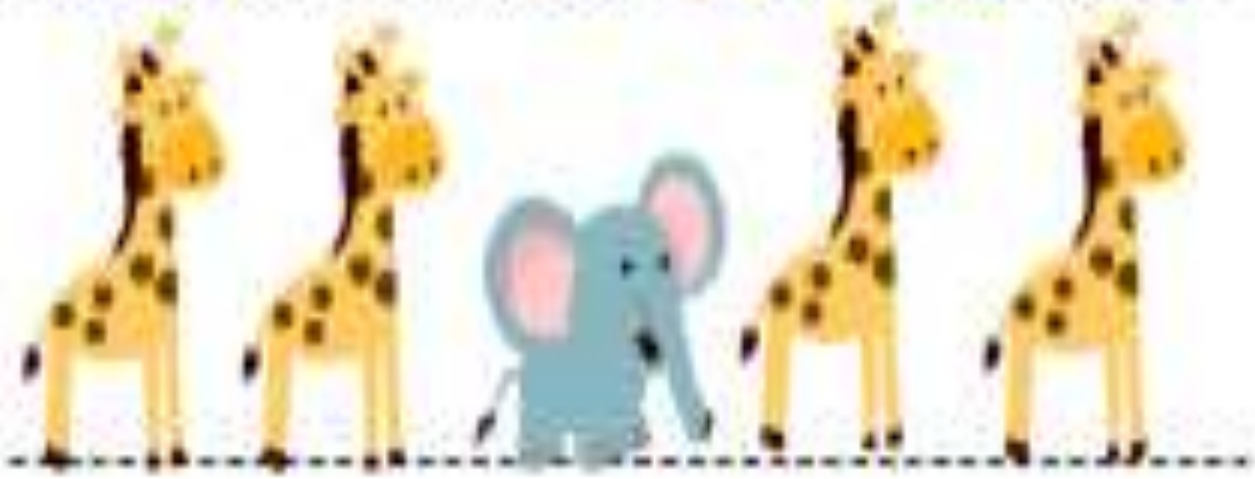

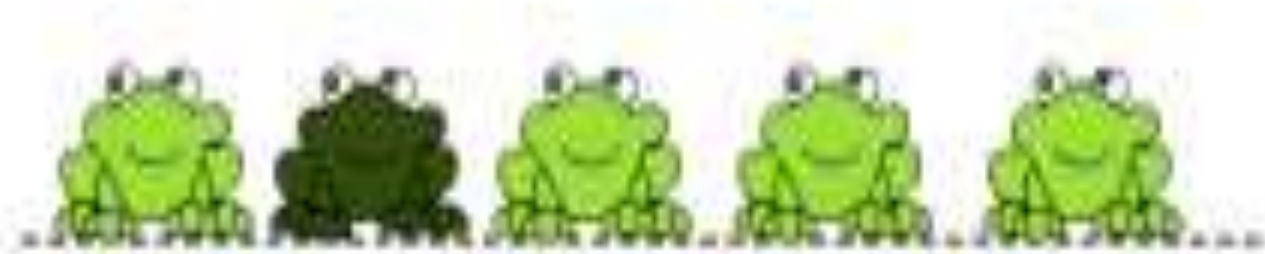

. circle the different one object.

Q.5 count and write.

Count the number of objects.

2 _____

_____

_____

_____

_____

_____

_____

_____

_____

_____

Q.6

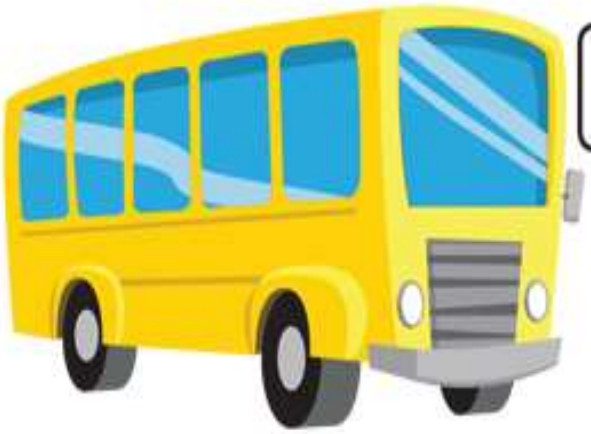

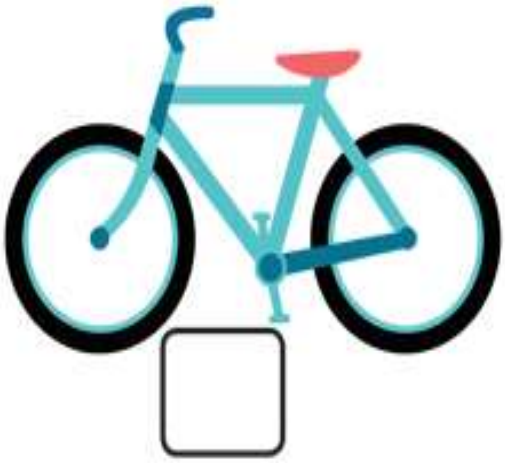

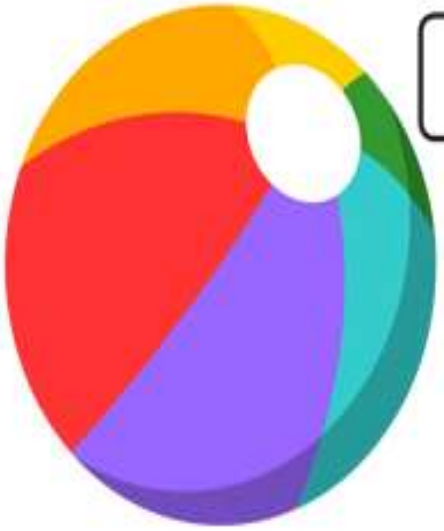

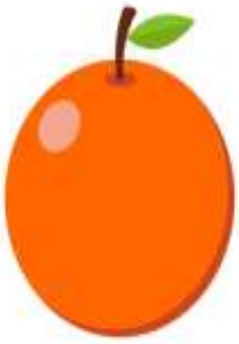

Tick the big object.

Q.7

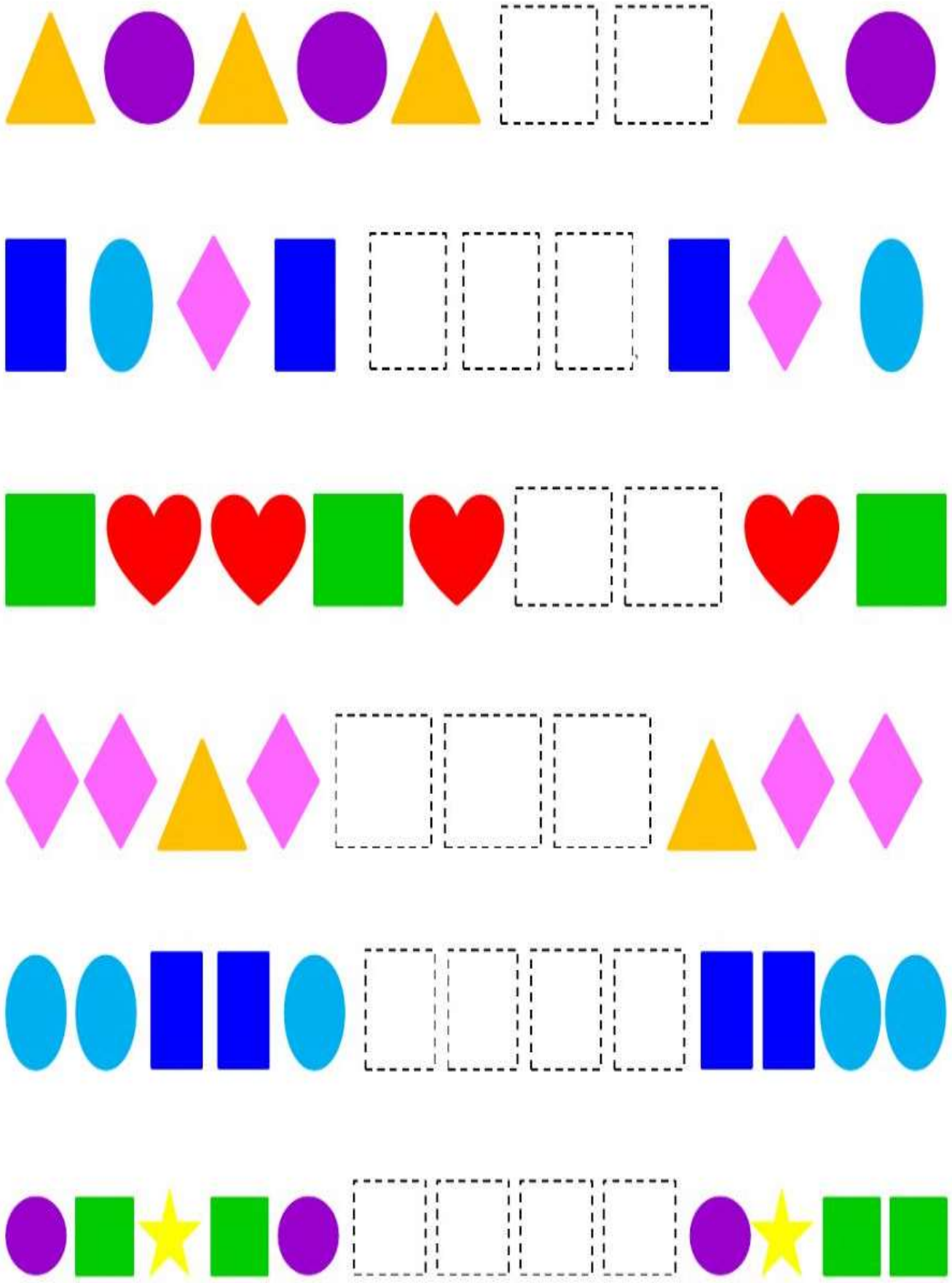

Complete the Pattern.

Q.8

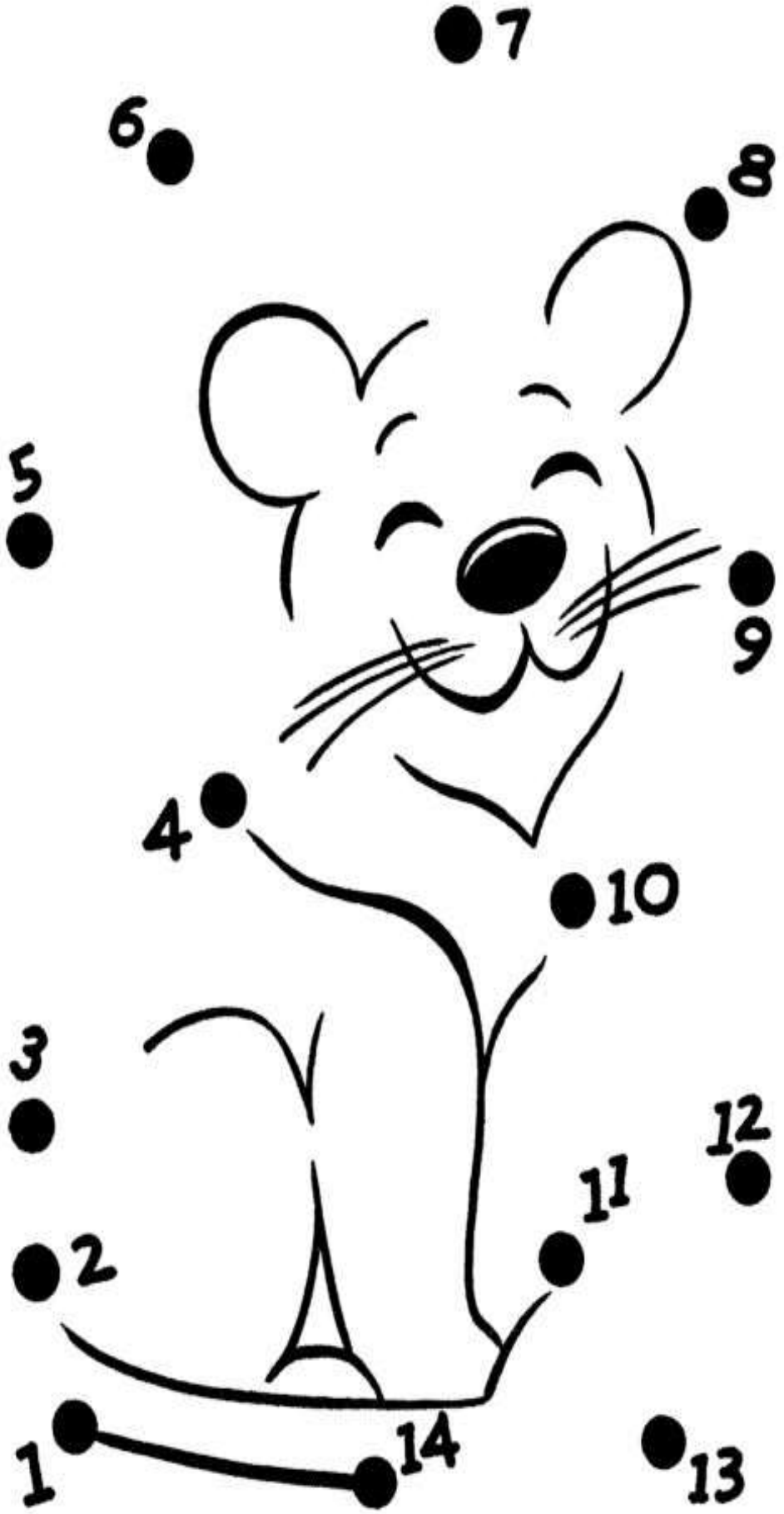

Make bear with join the dot and colour it.

Q.9

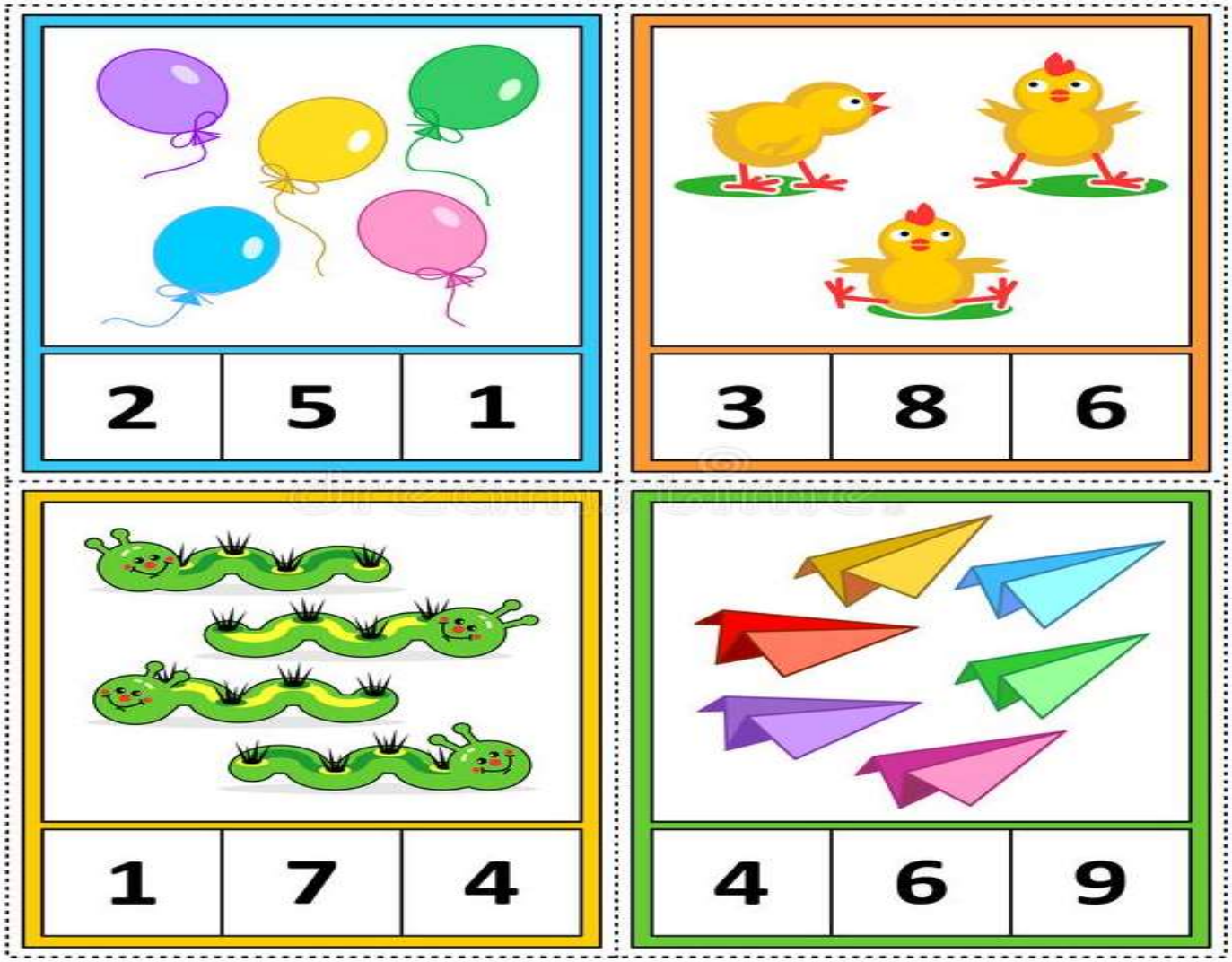

Count and Circle.

THANK YOU

STAY SAFE

STAY HOME